E

Symbiosis International University

SNAP Id

SNAP TEST 2008

Time: 120 minutes

Sunday December 21, 2008

Please read the following instructions carefully. Do not open the seal until the Invigilator instructs you to open.

1. Answer OMR Sheet is contained inside the Test Booklet. Make sure that the Answer OMR Sheet is not damaged in any way.
2. Use only a blue/black ball point pen to darken circles on Answer OMR Sheet.
3. Write your SNAP-Id and darken appropriate circles in the Answer OMR Sheet.
4. The sequence of the sections differs in each Booklet series. However as mentioned in SNAP Test 2008 Bulletin, the Sections remain the same;

Section	No. of Questions Mark 1 each	No. of Questions Marks 2 each	Total
General English	30	5	35
Quantitative & Data Interpretation & Data Sufficiency	30	5	35
General Awareness: General Knowledge, Current Affairs, Business	30	5	35
Analytical & Logical Reasoning	-	30	30
Total	90	45	135

5. You can do your Rough Work in blank pages or margins of the Booklet.
6. In the Answer OMR Sheet, darken the circles against the question numbers indicating your answers. For example, if your answer is B for a question, then darken as follows:

   A B C D

   ○ ● ○ ○

   Darken only one circle. If you darken more than one circle against any question, you will score zero mark.

7. For every wrong answer, you will score 25% negative marks.
8. Do not attempt to copy nor allow or help others in copying. Any malpractice will invalidate your candidature.
9. Return this Test Booklet and Answer OMR Sheet to the Invigilator before you leave the hall. Answer Sheet is valid only if it is returned with the Test Booklet.
10. Do not leave the hall at any point of time without handing over your Test Booklet and Answer Sheet to the Invigilator.
11. You may take the question paper back with you.
12. Once you go out of the hall, re-entry is not permitted.

Best Wishes!

www.StudyGuideIndia.com

General English Section

For the following 5 questions in this section, correct answers carry 2 marks each.

1. Match the following idiomatic references to parts of the human anatomy

1) palm	5) could not tolerate the insult
2) foot	6) to look at with envy and desire
3) eye	7) to put the blame on someone else
4) stomach	8) forced to pay the bill

a. 1-8, 2-6, 3-5, 4-7
b. 1-5, 2-7, 3-6, 4-8
c. 1-7, 2-8, 3-6, 4-5
d. 1-6, 2-8, 3-5, 4-7

2. Find the maximum number of times any one of the given words fits the sets of sentences

RAISE ARISE AROSE RISE

i) Opportunities will _____, and you must grab them.
ii) A hot wind _____ from the desert.
iii) I _____ at dawn on most days.
iv) A mood of optimism _____ among the people.

a. in all four sentences
b. in 3 sentences
c. in 2 sentences
d. in 1 sentence

3. Which two sentences in the following convey the same idea? Choose from the combinations listed below:

1) He is in a fool's paradise
2) He can't see the wood for the trees
3) He can't distinguish between reality and fancy.
4) He is unable to separate unimportant details from the really important ones

a. 2, 3
b. 2, 4
c. 1, 4
d. 1, 3

www.StudyGuideIndia.com

4. Find the correct match of grammatical function with usage for the word THEN.

Function	Usage
1) Noun	5) He was the then King of Nepal.
2) Adjective	6) I have not heard about him since then.
3) Adverb	7) He is not feeling well, then how can he possibly go for the picnic.
4) Conjunction	8) He was not a graduate then.

a. 1-8, 2-5, 3-7, 4-7
b. 1-6, 2-5, 3-8, 4-7
c. 1-7, 2-5, 3-6, 4-8
d. 1-8, 2-7, 3-6, 4-5

5. We can never make our beliefs regarding the world certain. Even scientific theory of a most rigorous and well-confirmed nature is likely to change over a decade or even tomorrow. If we refuse to even try to understand, then it is likely resigning from the human race. Undoubtedly life of an unexamined kind is worth living in other respects—as it is no mean thing to be a vegetable or an animal. It is also true that a man wishes to see this speculation domain beyond his next dinner.

From the above passage it is clear that the author believes that

a. men would do well not to speculate
b. progress in the scientific field is impossible
c. one should live life with the dictum 'what will be will be'
d. men are different from animals as far as their reasoning abilities are concerned.

www.StudyGuideIndia.com

For the following questions in this section, correct answers carry 1 mark each.

Directions for Question no. 6-11: Read the passage and answer within its context.

Rajendra K. Pachauri, head of the Intergovernmental Panel on Climate Change, is getting nightmares because of the Nano, Tata's soon-to-be-launched Rs. One lakh car. Sunita Narain of the centre for science and Environment (CSE) says that it isn't the Nano by itself but cars overall that gives her nightmares. The villains in my nightmares are either the Nano nor cars overall, but stupid government policies that subsidize and encourage pollution, adulteration and congestion

Sanctimonious greens call the Nano disastrous because of its affordability millions more will now clog roads and consume more fossil fuel. This is elitism parading as virtue. Elite greens own cars, but cannot stand the poorer masses becoming mobile, since the consequent will eat into the time of the elite!

More logical would be a protest against big cars that use more space and fuel, or highly polluting old cars. Instead green hypocrites aim at a new car with the lowest cost, best mileage and least emissions. The Nano will not burden us with too many cars. India has very few cars per person by world standards. London and New York have ultra-high car densities, yet have clearer air than Delhi. Our problem is too many policies, not too many cars.

We subsidize vehicles on a gargantuan scale invisible to lay folk. Roads and flyovers cost crores to build and maintain, yet road use is free(save on a few toll roads). Traffic police and lights are costly, yet are provided free. These invisible subsidies starve cities of funds to expand roads and public transport.

Land in cities now costs lakhs per square metre. Yet parking is free in the suburbs, and often costs just Rs. 10 day per day in city centres. A single parking space of 23 square meters land worth Rs. 40 lakhs. A car occupies more space than an office desk, yet the desk space pays full commercial rent while parking space costs just about Rs. 10 per day.

Daily parking charges range from $30(RS.630) in Washington to $30(Rs. 1260) in New York, CSE launched a sensible campaign to raise parking fees in Delhi to Rs. 120 per day, but was foiled. So, parking space now exceeds green space, a scathing comment on priorities.

The world price of crude oil has risen 13 fold since 1998 to over %139 per barrel, but Indian petrol prices have barely doubled. Left Front politicians, who once wanted to soak the rich, now want to subsidize them. Under-recoveries of oil companies' total may be Rs. 2,00,000 crore, even after a recent price hike. This is far more than the cost of Sarve Shiksha Abhiyan (education for all) and the Employment Guarantee Scheme put together.

We sanctimoniously lecture rich countries to reduce their green house emissions, yet subsidize our own. Diesel is subsidized to be cheaper than petrol. So, Indian car makers produce the highest proportion of diesel cars in the world. Diesel fumes contain suspended particles that are highly toxic. This subsidy kills.

So does kerosene provided at throwaway prices, ostensibly to benefit poor villagers. One third of all kerosene is used to adulterate petrol and diesel. This causes horrendous pollution even in the greenest of cars.

What's the way forward? We must abolish subsidies and raise taxes on vehicles and fuels to reflect their full social cost. The biggest but least visible subsidy is for parking, and we should start there.

www.StudyGuideIndia.com

Many car owners in the West take public transport to work since parking space downtown is costly and scarce. We should levy parking fees on an hourly, not daily, basis. Rs. 10 per hour could be a starting point in the metros.

In parts of Tokyo, you cannot own a car unless you own a private parking space. This is too extreme for India, but indicates the future path. If we charge owners the full social cost of parking, people will buy smaller and perhaps fewer vehicles, and fewer still will take them to work. That will slash congestion and pollution.

Cities should levy stiff annual taxes on vehicles, not a one-time tax, and use the revenue to constantly expand public transport and roads. This will create economic synergy: Private transport will finance public transport. London and New York have high density public transport as well as high car density.

Apart from underground rail, cities need elevated roads to ease congestion and pollution. Lata Mangeshkar helped kill a proposal for an elevated road near her Mumbai flat: perhaps she felt her throat and singing would be affected. She did not care that the throats of poor people living on the pavements were far worse affected by fumes, and might get relief if some fumes were diverted to a higher level. What elitism!

Next, some medicine that will be really bitter, politically. The excise duty on all automotive vehicles should be raised to reflect their social costs. Fuel subsidies should be abolished. Price differentials between petrol, diesel and kerosene should be removed, ending incentives for adulteration. Diesel cars should bear a heavy additional cess to finance improve healthcare for those affected by their emission of harmful particulate matter.

That is a long, politically difficult agenda. Only part of it will ever be achieved. Yet that is the way to go, rather than agitate the Nano.

www.StudyGuideIndia.com

6. By 'Sanctimonious greens' the writer refers to
    a. aristocratic environmentalists
    b. the rich
    c. environmentalists with a 'holier than thou' attitude
    d. those who decry deforestation

7. The elite are
    a. jealous of Nano owners
    b. afraid of traffic jams and depletion of fossil fuel
    c. afraid of reaching their destinations late
    d. full of disdain that the poor can afford cars

8. The paradox of the situation is that
    a. bigger cars mean more fuel, more space and more pollution
    b. though India has fewer cars the Nano will bring more pollution
    c. London and New York have more cars and less pollution
    d. though India is smaller than the US its cars cause more pollution

9. In saying 23 square metres of parking space costs 40 lakhs, the writer is _____
    a. caustic
    b. exaggerating
    c. sarcastic
    d. ironical

10. The writer blames India for

    a. subsidizing kerosene whereby greenhouse emissions are indirectly subsidized
    b. subsidizing diesel
    c. for increasing the cost of parking by the hour
    d. for not making it mandatory for car owners to own parking space

11. The most suitable title for this passage is

    a. Polluting Politics
    b. No No Nano
    c. Submerge Subsidies
    d. More Cars, Less Pollution

---

12. The plural of Virus is

    a. Viruses
    b. Virae
    c. Virii
    d. Virus

13. If the following segments of a sentence are to be rearranged in logical order as A, B, C, D where would '3' be placed

    1) to see that students do not altogether forget to write especially during exam time
    2) the education groups are now asking for hand writing classes
    3) thanks to mobile testing and computer literacy
    4) writing in long hand is becoming a vanishing art

    a. A
    b. B
    c. C
    d. D

14. If leaf is to leaves and knife is to knives, then belief is to --------

    a. beliefs
    b. believes
    c. belief
    d. believing

15. Choose the sentence where the underlined word is used correctly.

    a. This latest novel is a <u>pedestrian</u> story about spies.
    b. The exam paper is not <u>pedestrian</u> but difficult.
    c. This is the <u>pedestrian</u> highway.
    d. Every week we are forced to listen to a <u>pedestrian</u> lecture.

16. When the fire alarm rang _____ left the building immediately

    a. all
    b. everyone
    c. all the people
    d. every person

www.StudyGuideIndia.com

17. In the following sentence choose the erroneous segment/s

A B C

He is one of those people / who thinks / he owns the world

a. Error in segment A
b. Error in segment B
c. Error in segment A & C
d. Error in segment B & C

18. Choose the correct meaning for the word:
cynic-

a. the person who is selfish
b. the person who is concerned about others
c. the person who isn't misanthropic
d. the person who believes that people always act from selfish motives

19. Choose the word with correct spelling

a. categories
b. diarrhea
c. omission
d. inaugurate

20. Pick out the right sentences.

1. I will go with you.
2. There was nobody I could go with.
3. I have a glass with painting on it.
4. The curtains do not match with the furniture.

a. 1 & 2
b. 2 & 3
c. 1 & 4
d. all

21. About the following pair of phrases, choose the correct option.

i. A two days' visit
ii. A two day's visit

a. The first phrase is erroneous
b. The second phrase is erroneous
c. Both phrases are erroneous
d. Both phrases are correct

www.StudyGuideIndia.com

Directions for Question No. 22 – 24: Read the following passage and answer within its context.

Nearly two thousand years have passed since a census decreed by Caesar Augustus became part of the greatest story ever told. Many things have changed in the intervening years. The hotel industry worries more about overbuilding than overcrowding, and if they had to meet an unexpected influx, few inns would have managed to accommodate the weary guests. Now it is the census taker that does the travelling in the fond hope that a highly mobile population will stay put long enough to get a good sampling. Methods of gathering, recording and evaluating information have presumably been improved a great deal. And where then it was the modest purpose of Rome to obtain a simple head count as an adequate basis for levying taxes, now batteries of complicated statistical series furnished by governmental agencies and private organizations are eagerly scanned and interpreted by sages and seers to get a clue for future events.

The Bible does not tell us how the Roman census takers made out, and as regards our more immediate concern, the reliability of present-day economic forecasting, there are considerable differences of opinion. They were aired at the celebration of the 125th anniversary of the American Statistical Association. There was the thought that business forecasting might well be on its way from an art to a science, and some speakers talked about new-fangled computers and high-faulting mathematical systems in terms of excitement and endearment, which we, at least in our younger years when these things mattered, would have associated more readily with the description of a fair maiden.

But others pointed to a deplorable record of highly esteemed forecasts and forecasters with a batting average below that of the Mets and the President-elect of the Association cautioned that "high-powered statistical methods are usually in order where the facts are crude and inadequate, statisticians assume."

We left his birthday party somewhere between hope and despair and with the conviction, not really newly acquired, that proper statistical methods applied to ascertainable facts have their merits in economic forecasting as long as neither forecaster nor public is deluded into mistaking the delineation of probabilities and trends for a prediction of certainties of mathematical exactitude.

22. According to the passage, taxation in Roman times were based on

    a. mobility
    b. wealth
    c. population
    d. census takers

23. The author refers to the Mets primarily in order to

    a. show that sports do not depend on statistics
    b. contrast verifiable and unverifiable methods of record keeping
    c. indicate the changes in attitudes from Roman days to the present
    d. illustrate the failure of statistical predictions.

24. The author's tone can best be described as

    a. jocular
    b. scornful
    c. pessimistic
    d. humanistic

---

www.StudyGuideIndia.com

25. Disinterested is closest in meaning to

    a. bored
    b. unbiased
    c. not interested
    d. indifferent

26. Choose the option which is the nearly opposite in meaning to BERATE

    a. grant
    b. praise
    c. refer
    d. purchase

27. Arrange the following in the right order to make a complete sentence

    i. with interconnected vibrating balls and springs
    ii. in a naïve sense, a field in physics may be envisioned as if space were filled
    iii. as the displacement of a ball from its rest position
    iv. and the strength of the field can be visualized

    a. ii, i, iv, iii
    b. i, ii, iii, iv
    c. iv, iii, ii, i
    d. iii, iv, i, ii

28. Find the odd one out

    a. latent
    b. natural
    c. inborn
    d. inherent

29. He told the teacher that _____.

    a. he was liked by the whole class
    b. you are liked by the whole class
    c. he is liked by the whole class
    d. you were liked by the whole class

30. Match the several meanings of the word COMPLEX with their appropriate usages.

Meaning	**Usage**
1) complicated	5) A new sports complex is coming up for the Common Wealth Games.
2) abnormal state of mind	6) Culture is a complex whole of many things.
3) group of structures	7) She has a complex about being overweight.
4) mixture	8) His motives in carrying out the crime were complex.

    a. 1-6, 2-8, 3-7, 4-5
    b. 1-8, 2-7, 3-5, 4-6
    c. 1-5, 2-7, 3-6, 4-8
    d. 1-8, 2-5, 3-6, 4-7

www.StudyGuideIndia.com

31. Which does not make a sensible word/phrase when added to the word:

    Honey
    a. pot
    b. suckle
    c. comb
    d. taste

Directions for Question No. 32-34: Read the passage carefully and answer within the context.

In September of 1929, traders experienced a lack of confidence in the stock market's ability to continue its phenomenal rise. Prices fell. For many inexperienced investors, the drop produced a panic. They had all their money tied up in the market, and they were pressed to sell before the prices fell even lower. Sell orders were coming in so fast that the ticker tape at the New York Stock Exchange could not accommodate all the transactions.

To try the reestablish confidence in the market, a powerful group of New York bankers agreed to pool their funds and purchase stock above current market values. Although the buy orders were minimal, they were counting on their reputations to restore confidence on the part of the smaller investors, thereby affecting the number of sell orders. On Thursday, October 24, Richard Whitney, the Vice President of the New York Stock Exchange and a broker for the J.P. Morgan Company, made the effort on their behalf. Initially it appeared to have been successful, then, on the following Tuesday, the crash began again and accelerated. By 1932, stocks were worth only twenty percent of their value at the 1929 high. The results of the crash had extended into every aspect of the economy, causing a long and painful depression, referred to in American history as the Great Depression.

32. The New York bankers counted on –
    a. Current market values
    b. The number of sell orders
    c. Confidence
    d. Their reputation

33. The cause of downfall of share market was-
    a. Inexperienced investors
    b. Phenomenal decrease
    c. Lack of confidence in stock market's ability
    d. Panic amongst investors

34. Choose the word in the passage that is an antonym of the 'minimal'
    a. Negligible
    b. Minimum
    c. Maximal
    d. Significant

---

35. Identity the correct sentence.
    a. The office is opposite to the bank.
    b. The office is opposite the bank.
    c. The office is opposite from the bank.
    d. The office is opposite of the bank.

www.StudyGuideIndia.com

Analytical & Logical Reasoning Section

For all questions in this section, correct answers carry 2 marks each.

36.

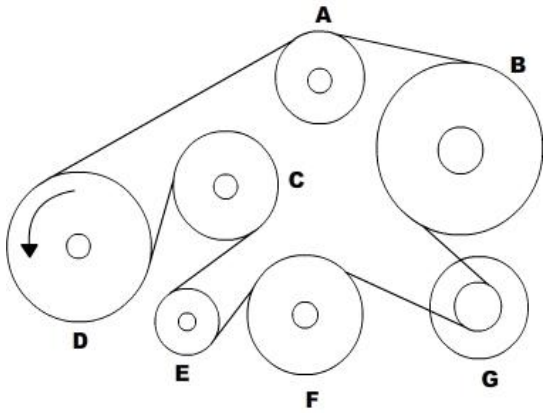

A band passes around all the wheels so that they can be turned by the driving wheel. When the driving wheel turns in the direction shown. Which way will the wheel B turn?

    a. Clockwise
    b. Cannot move
    c. Anti-clockwise
    d. Either way

37. In a certain language, (A) 'Sun shines brightly' is written 'ba lo sul'; (B) 'Houses are brightly lit' is written as 'kado udo ari ba'; and (C) 'Light comes from sun' as 'dapi kup lo nro'. What words will be written for 'sun' and 'brightly'?

    a. Lo, ba
    b. ba, lo
    c. snl, lo
    d. ba, sul

38.

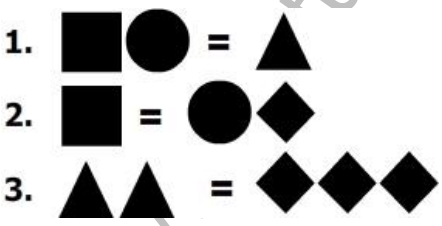

Given are the following three equations:

How many circles are equivalent to a square, as per the ratios in the three given equations?

a.
b.
c.
d.

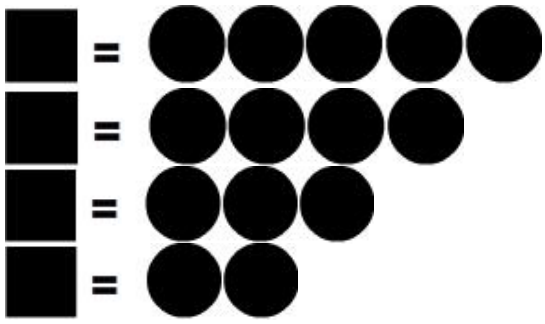

39. Each child in a family has at least 4 brothers and 3 sisters. What is the smallest number of children the family might have?
    a. 7
    b. 8
    c. 9
    d. 10

40. In the following question two statements are followed by two conclusions numbered I and II. Assume the two statements are true even if they are at variance with commonly known facts. Then pick the correct answer from the choices given below.

    A. Only conclusion I follows
    B. Only conclusion II follows
    C. Both conclusions I & II follow
    D. Neither conclusion I nor conclusion II follows

    Statements: Some doctors are fools. Joshi is a doctor.

    Conclusions: **I.** Joshi is a fool.
    II. Some fools are doctors.

    a. A
    b. B
    c. C
    d. D

41. Debu walks towards the east then towards North and turning 45° right walks for a while and lastly turns towards left. In which direction is he walking now?
    a. North
    b. East
    c. South-East
    d. North-East

www.StudyGuideIndia.com

Directions for question No. 42-44: Read the following instructions and answer.

I. There is a rectangular wooden block of length 4 cm, height 3 cm and breadth 3 cm.
II. The two opposite surfaces of 4 cm × 3 cm are painted yellow on the outside
III. The other two opposite surfaces of 4 cm × 3 cm are painted red on the outside.
IV. The remaining two surfaces of 3 cm × 3 cm are painted green on the outside.
V. Now, the block is cut in such a way that cubes of 1 cm × 1 cm × 1 cm are created.

42. How many cubes will have only one colour?
    a. 10
    b. 12
    c. 14
    d. 18

43. How many cubes will have no colour?

    a. 1
    b. 2
    c. 4
    d. 8

44. How many cubes will have any two colours?

    a. 34
    b. 24
    c. 16
    d. 12

---

45. Read the following about the grid given below and answer.

    - The cells in this grid contain the digits 1 to 0 in random order.
    - Column A contains no odd digits.
    - Cell C3 minus Cell C2 equals 4.
    - The sum of three digits in Row 1 is 17.
    - Number 7 is in Column B; its left hand neighbor is not 4.
    - The digits of Column C add upto 14.
    - 2 is not in the same horizontal row as 8; and 9 is not immediately below 3.

    Which cell holds the number 9?

    a. B1
    b. B3
    c. C2
    d. C1

	A	B	C
1			
2			
3			

www.StudyGuideIndia.com

46. Replace the question mark with the right option.
    4, 32, 288, ?, 31680

    a. 25600
    b. 2880
    c. 7420
    d. 10000

47. In the Sunday bazzar, Jamuna sells her lemons at Rs. 0.50 for two. Her neighbor Seema has a little smaller lemons; she sells hers at Rs. 0.50 for three. After a while, when both ladies have the same number of lemons left, Seema is called away. She asks her neighbor to take care of her goods. To make things simple, Jamuna puts all lemons in one big pile, and starts selling five lemons per one rupee. When Seema returns, at the end of the day, all lemons have been sold. But when they start dividing the money, there appears to be a shortage of Rs. 3.50. Supposing they divide the money equally, how much does Jamuna lose with deal?

    a. Rs. 10.50
    b. Rs. 11.50
    c. Rs. 42.00
    d. Rs. 52.50

48. There are two cups, one containing orange juice and one containing an equal amount of lemonade. One teaspoon of the orange juice is taken and mixed with the lemonade. Then a teaspoon of this mixture is mixed back into the orange juice. Is there more lemonade in the orange juice or more orange juice in the lemonade?

    a. More orange juice in the lemonade
    b. More lemonade in the orange juice
    c. Equal amount of each juice between the two cups
    d. None of the above

49. Consider the statement and decide which of the assumptions are implicit:-

    "In the present period of economic hardships, education and small family norm may lead the nation to progress and prosperity"

    Assumptions: A. Education and small family norms are directly related to nation's progress.

    B. Big families find it difficult to bear the cost of education.

    a. Only A is implicit.
    b. Only B is implicit.
    c. Both A and B are implicit
    d. Neither A nor B is implicit.

50.

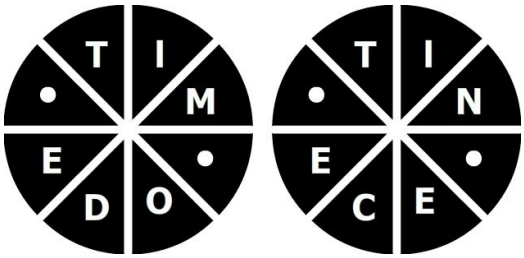

Fill in the blanks to find out two words that are synonyms

    a. KS, ST
    b. MS, NT
    c. ST, DN
    d. MS,DN

51. Beautiful beaches attract people, no doubt about that. Just look at the city's most beautiful beaches, which amongst the most overcrowded places in the state.

    Which of the following exhibits a pattern of reasoning similar to the one exhibited in the argument above?

    a. Moose and bear usually appear at the same drinking hole at the same time of the day. Therefore, moose and bear must be feeling thirsty at about the same time.
    b. Children who are scolded severely tend to misbehave more often than other children. Hence if a child is not scolded severely, that child is less likely to misbehave.
    c. During warm weather my dog suffers more fleas than during cool weather. Therefore, fleas must thrive in a warm environment.
    d. Tally accounting software helps increase the work efficiency of its users. As a result, these users have more time for other activities.

www.StudyGuideIndia.com

52. Abdul, Mala and Chetan went bird watching. Each of them saw one bird that none of the others did. Each pair saw one bird that the third did not. And one bird was seen by all three. Of the birds Abdul saw, two were yellow. Of the birds mala saw, three were yellow. Of the birds Chetan saw, four were yellow. How many yellow birds were seen in all? How many non-yellow birds were seen in all?

    a. 7 yellow birds and 3 non yellow birds
    b. 5 yellow birds and 2 non yellow birds
    c. 4 yellow birds and 2 non yellow birds
    d. 3 yellow birds and 2 non yellow birds

53. In each of the following two sets I & II, find the word or pair of words different from the other three words or pair of words:

I:	J. Lake	K. Brook	L. Stream	M. River
II:	J. Weighty-Heavy	K. Broad-Wide	L. Big-Large	M. Tiny-Small

    a. I-J, II-J
    b. I-K, II-M
    c. I-K, II-J
    d. I-J, II-K

54.

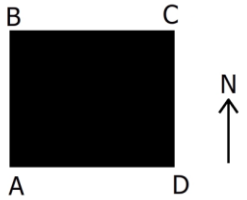

A, B, C and D are standing on the four corners of a square field as shown in the figure. From the positions shown in the figure, A walks to North position and B walks to the East position while C decides to walk two sides in anticlockwise direction. B walks to North and then changes his mind to take the previous position. Identify the choice with correct positions.

    a. A & B occupy the same position.
    b. C & D occupy the same position.
    c. D & B are in their original positions.
    d. B & C are diagonally opposite positions.

55. A gambler bet on a horse race, but the bookee wouldn't tell him the results of the race. The bookee gave clues as to how the five horses finished – which may have included some ties – and wouldn't pay the gambler off unless the gambler could determine how the five horses finished based on the following clues:
    - Penn Fe finished before Night Marvel and after Wish Bones.
    - Wish Bones tied with Penn Fe if and only if Hallelujah did not tie with Sundae.
    - Penn Fe finished as many places after Sundae as Sundae finished after Wish Bones if and only if Wish Bones finished before Night Marvel.

    The gambler thought for a moment, then answered correctly. How did the five horses finish the race?

    a. Sundae came in first. Wish Bones and Hallelujah tied for second place. Penn Fe came fourth. Night Marvel came in fifth.
    b. Wish Bones came in first. Sundae and Penn Fe tied for second place. Hallelujah came in fourth. Night Marvel came in fifth.
    c. Wish Bones came in first. Sundae and Hallelujah tied for second place. Penn Fe came in fourth. Night Marvel came in fifth.
    d. Penn Fe came in first. Night Marvel and Hallelujah tied for second place. Wish Bones came in fourth. Sundae came in fifth.

www.StudyGuideIndia.com

56. In a school drill, a number of children are asked to stand in a circle. They are evenly spaced and the 6th child is diametrically opposite the 16th child. How many children are made to stand in the circle?
    a. 16
    b. 20
    c. 22
    d. None of the above

57. In this question insert the missing number at the sign of interrogation.
    a. 62
    b. 72
    c. 60
    d. 70

8	4	9	5
5	7	3	4
3	4	5	8
39	44	60	?

58. Steel cylinders are made so that each one has a large and small hole through the middle. In the drawing six cylinders have been stacked on top of each other. To stop the cylinders from rolling on the smooth floor they are wedged by heavy blocks at each side of bottom row. If the heavy blocks are removed what would be the position of the cylinder when they stopped rolling?
    a. A
    b. B
    c. C
    d. D

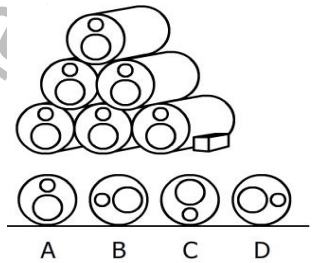

Directions for Question No. 59- 61: Use the information given below to answer.

i. There is a group of 5 persons A, B, C, D and E
ii. In the group there is one badminton player, one chess player and one tennis player
iii. A and D are unmarried ladies and they do not play any games
iv. No lady is a chess player or a badminton player
v. There is a married couple in the group of which E is the husband
vi. B is the brother of C and is neither a chess player nor a tennis player

59. Which of the groups has only ladies?
    a. ABC
    b. BCD
    c. CDE
    d. None of the above

60. Who is the tennis player
    a. B
    b. C
    c. D
    d. E

61. Who is the wife of E?
    a. A
    b. B
    c. D
    d. None of the above

www.StudyGuideIndia.com

62. Consider the following statements and answer the question.

M, N, O and P are all different individuals.

M is the daughter of N.

N is the son of O.

O is the father of P.

Which among the following statements is contradictory to above premises?

a. P is the father of M.
b. O has three children.
c. M has one brother.
d. M is the daughter of O.

63. The Drawing shows a cross section where the land meets the sea. The section covered is 5 kilometers. On a hot day, in which direction, indicated by four arrows, is the wind most likely to blow?

a. A
b. B
c. C
d. D

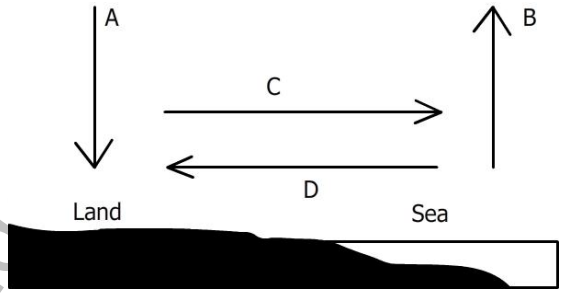

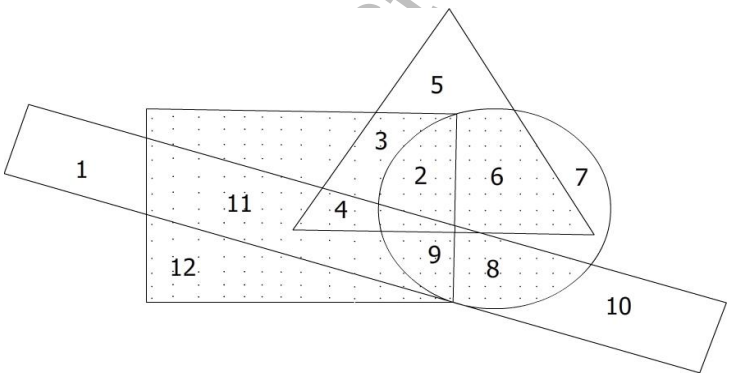

Direction for Question No.64-65: In the diagram below, the circle stands for 'educated', square stands for 'hard working', triangle for 'urban people' and rectangle for 'honest'. The different regions of the diagram are numbered from 1 to 12. Study the diagram carefully and answer the questions:

64. Uneducated urban hard-working and honest people are indicated by:

a. 3
b. 11
c. 9
d. 4

65. Non-urban educated people who are neither hard-working nor honest are indicated by:

a. 5
b. 7
c. 10
d. 11

General Awareness Section

For the following 5 questions in this section, correct answers carry 2 marks each.

66. A. M. Touring award is considered as the Nobel Prize in the field of computers, given annually by Association for Computing Machinery co-sponsored by Intel and Google. Who was A. M. Touring in whose memory the award was instituted?
    a. First Chairman of Intel.
    b. A British Mathematician
    c. The legendary Dean of Stanford who revolutionized the computer education in the US.
    d. An US cognitive scientist in the field of artificial Intelligence (AI) and co-founder of Massachusetts Institute of Technology's AI laboratory.

67. Find the most accurate description of 'Bt Cotton'.
    a. A Variety of cotton that grows fast
    b. A genetically modified crop of cotton whose DNA has been altered by introducing an extra gene.
    c. A variety of cotton that is immune to diseases.
    d. A genetically modified crop of cotton whose DNA has been designed in the lab.

68. Las Vegas, US-based tour operator AMX Company has filed a trademark patent for which of the following Tagline?
    a. "Gods Own Country"
    b. "Heaven on Earth"
    c. "Discover Incredible India"
    d. "Come Alive with India"

69. Which out of the following holds the highest number of shares of ICICI Bank?
    a. Banks Financial Institutes and Insurance
    b. FIIs
    c. General public
    d. Private Corporate Bodies

70. Indian Standard time is based on the longitude of 82.5 degrees passing through which of the following places?
    a. Mirzapur, U.P.
    b. Jabalpur, M.P.
    c. Nagpur, Maharashtra
    d. Jaipur, Rajasthan

www.StudyGuideIndia.com

For the following questions in this section, correct answers carry 1 mark each.

71. The Black Box of an aircraft is an important part as all the conversations and data are recorded therein. Although it is named black box, but its color is not black. What is the color of the black box in a commercial airplane?

    a. Brown
    b. Yellow
    c. Red
    d. Orange

72. Find the person who plays the odd sport out of the following.

    a. Navaratilova
    b. Michael Phelps
    c. David Beckham
    d. Prakash Padukone

73. Sariska and Ranthambore are the reserves for which of the following animals?

    a. Lion
    b. Deer
    c. Tiger
    d. Bear

74. March, 2008 witnessed a turning point in the history of which of the following Himalayan Kingdoms when democracy was ushered in replacing monarchy?

    a. Bhutan
    b. Nepal
    c. Sikkim
    d. None of these

75. Neil Armstrong brought back a rock from the moon. On earth

    a. The mass of the rock will change
    b. The weight of the rock will change
    c. Mass and weight will change
    d. None of the above

76. Milk, Cheese and Eggs are the source of

    a. Vitamin C & A
    b. Vitamin A & D
    c. Vitamin C & D
    d. Vitamin B & C

77. In August 2008, India's longest runway for the passenger aircraft was commissioned in:

    a. Mumbai
    b. New Delhi
    c. Hyderabad
    d. Bangalore

www.StudyGuideIndia.com

78. The first ever public hearing in India, almost like a referendum, on the fate of SEZ was held during the month of September 2008 in / at _____
    a. Verna IT/ ITeS SEZ in Goa.
    b. Haryana for Reliance Haryana SEZ.
    c. Pen, Maharashtra.
    d. POSCO India, Steel SEZ Phase II, Orissa.

79. Al Ahram is
    a. A University in Damascus.
    b. A Newspaper in Cairo.
    c. A Mosque in Riyadh.
    d. A Small mountain range in Jordan.

80. India's largest and first multi-national pharmaceutical giant Ranbaxy is being bought over by _____
    a. Matrix Pharma.
    b. GVK Bio-sciences.
    c. Merck.
    d. None of these.

81. Find the odd product out of the following:
    a. Pamper
    b. Dove
    c. Tide
    d. Pantene

82. In the internet sphere, 'Opera' is the name of a :
    a. Web conference site
    b. Web advertising firm.
    c. Software for webinars
    d. Web browser.

83. Which of the following pair is not correct?
    a. Shahid Parvez: Sitar
    b. Rashid Khan: Vocal Music
    c. Ayaan Ali Khan: Sarod
    d. Romu Muzumdar: Guitar

84. At what frequency SENSEX calculation is carried out?
    a. Every half an hour.
    b. Every hour.
    c. Real time.
    d. 6 times a day.

85. The second largest manufacturer of CD's, DVD's and other optical media in the world is:
    a. Sony
    b. Intel
    c. Philips
    d. Moser Baer

www.StudyGuideIndia.com

86. Which of the following is a legal right and not a fundamental right
    a. Right to Liberty of thought and expression
    b. Right against exploitation
    c. Right to property
    d. Right to practice religion

87. The term Net Shot is associated with
    a. Badminton
    b. Tennis
    c. Table Tennis
    d. Volley Ball

88. What is Dry Ice?
    a. Solidified Carbon Dioxide
    b. Transparent plastic decoy which looks like ice
    c. Sulfur dioxide at -57 degree Celsius
    d. Chemically treated ice to make it dry.

89. The rail-based mass rapid transit system in Mumbai has been awarded to a consortium of companies led by:
    a. Reliance Infrastructure
    b. Reliance Industries
    c. GMR Infrastructure
    d. Lanco Infrastructure

90. If bilirubin is high in a human body, which organ is most affected?
    a. Pancreas
    b. Liver
    c. Kidney
    d. Large Intestine

91. Who of the following is one of the most celebrated Photo Journalists in India?
    a. Gautam Rajadhyaksha
    b. Raghu Rai
    c. Anjii Reddy
    d. Sudhir Das

92. Inflation implies
    a. Rise in budget deficit
    b. Rise in general price index
    c. Rise in price of consumer goods
    d. Rise in money supply

93. The India-US Nuclear Deal is called 123 Agreement. What does 123 denote?
    a. The deal governed by the clause number 123 of International Atomic Energy Agency, in the context of peaceful use of atomic energy.
    b. This number denotes a cluster of clauses of Hyde Act of US Government
    c. This is the simple number related to chain reaction for creation of atomic energy.
    d. Section 123 of the US Atomic Energy Act.

www.StudyGuideIndia.com

94. In the United States of America, the President is elected

a. By the electorate
b. By the electoral college
c. By the two national political parties
d. By the U.S. congress

95. The term "Uruguay Round" is associated with an important world organization. Which one?

a. UNDP
b. GATT
c. WTO
d. World Bank

96. Siebel is a software firm that is now taken over by:

a. IBM
b. Accenture
c. Gartner
d. Oracle

97. First Indian motion picture insured by a General Insurance company is

a. Hum Apke Hain Kaun
b. Taal
c. Dil Se
d. Ashoka

98. India's first coalition government in New Delhi was formed under the leadership of:

a. V. P. Singh
b. P. V. Narasimharao
c. Morarji Desai
d. Atal Behari Vajpayee

99. WiMax stands for:

a. Wireless internet for microwave access
b. Wireless inter-operability for microwave access
c. Worldwide internet for microwave access
d. Worldwide inter-operability for microwave access

100. El Nino is

a. A Sea storm
b. A war ocean current
c. A tropical disturbance
d. Another name of typhoon

www.StudyGuideIndia.com

Quantitative and Data Interpretation & Sufficiency Section

For the following 5 question in this section, correct answers carry 2 marks each.

101.

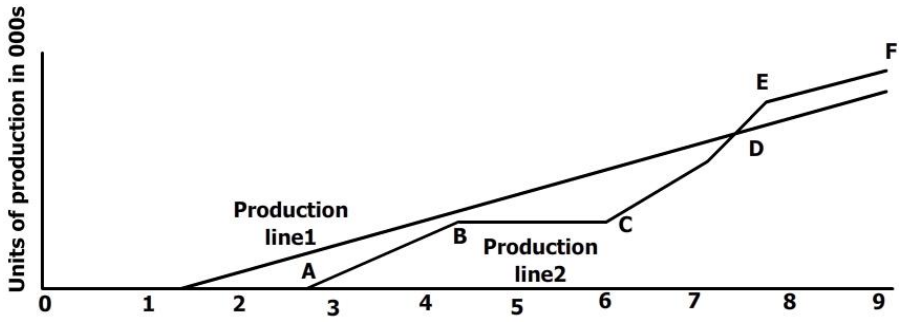

A factory is to commission two production lines. Production line 1 is to use existing technology. Production line 2 is to use the latest innovation in technology and, while promising to achieve considerable advances in productivity, it will take longer to start and is likely to experience teething problems. Graph indicates the productive record of each product line. Refer to the graph to answer the following

A. Can the duration of reported breakdown be established?
B. Can the loss of production b e quantified?
   a. Both questions A and B can be answered
   b. Only A question can be answered
   c. Only B question can be answered
   d. Neither question can be answered

102. From a book, a number of consecutive pages are missing. The sum of the page numbers of these pages is 9808. Which pages are missing?
   a. The page 9808 is missing.
   b. The Pages 291 up to 322 are missing.
   c. The pages 291 up to and including 322 are missing
   d. Either a or c.

103. In the following series find the one number that is wrong

   2, 3, 13, 37, 86, 167, 288.
   a. 3
   b. 13
   c. 37
   d. 86

104. Two sea trawlers left a sea port simultaneously in two mutually perpendicular directions. Half an hour later, the shortest distance between them was 17 km and another 16 minutes later, one sea trawler was 10.5. Km farther from the original than the other. Find the speed of each sea trawler.
   a. 16 km/hr, 30 km/hr
   b. 18 km/hr, 24 km/hr
   c. 20 km/hr. 22 km/hr
   d. 18 km/hr, 36 km/hr

www.StudyGuideIndia

105. The image below indicates the number of residents at 5 hotels on 1 Feb and 1 July 1998. Which hotel had the greatest increase in the total number of adult residents on 1 July 1998 compared with 1 Feb of that year?

01-Feb-98				
Hotel	Female Adults	Male Adults	Female Children	Male Children
	32	64	8	11
W	11	28	3	2
X	47	84	14	7
Y	22	42	5	6
Z	63	104	18	23

01-Jul-98				
Hotel	Female Adults	Male Adults	Female Children	Male Children
V	41	73	16	14
W	18	37	7	6
X	47	92	12	17
Y	37	59	19	13
Z	81	112	26	20

a. V
b. W
c. Y
d. Z

For the following questions in this section, correct answers carry 1 mark each.

106. This question consists of a question and two statements numbered I and II. Decide whether the data given in the statements are sufficient to answer the question.
What is the 57th number in a series of numbers?
I. Each number in the series is three more than the preceding number.
II. The tenth number in the series is 29.

a. The Data in Statement I alone is sufficient to answer the question while the data in Statement II alone is not sufficient to answer the question.
b. The data in Statement II alone is sufficient to answer the question, while the data in Statement II alone is not sufficient to answer the question.
c. If the data either in Statement I or Statement II alone are sufficient to answer the question.
d. If the data in both Statements I and II together is necessary to answer the question.

107. The cost of levelling and turfing a square field at Rs. 160 per hectare is Rs. 2624.40 The cost of surrounding it with a railing costing 25 paise per metre is:

a. Rs. 350
b. Rs. 375
c. Rs. 400
d. Rs. 405

108. When the Sun ray's inclination from 30° and 60°, the length of the shadow of a tower decreases by 60 m. Find the height of the tower.

a. 50.9 m
b. 51.96 m
c. 48.8 m
d. None of these

www.StudyGuideIndia.com

Directions for Question No. 109 – 112: A survey of movie goers from five cities A, B, C, D and E is summarized below. The first column gives the percentage of viewers in each city who watch less than one movie a week. The second column gives the total number of viewers who view one or more than movies per week.

City	I	II
A	60	2400
B	20	3000
C	85	2400
D	55	2700
E	75	8000

109. How many viewers in the city C watch less than one movie a week?
   a. 2040
   b. 13600
   c. 16000
   d. 3600

110. Which city has the highest number of viewers who watch less than one movie a week?
   a. City E
   b. City D
   c. City B
   d. City C

111. A city with second lowest number of movie watchers is
   a. City E
   b. City D
   c. City B
   d. City C

112. The total number of all movie goers in the five cities who watch less than one movie per week is
   a. 50000
   b. 36000
   c. 18500
   d. 45250

113. The 288th term of the sequence a, b, b, c, c, c, d, d, d, d… is
   a. u
   b. v
   c. w
   d. x

114. The inequality of $p^2 + 5 < 5p + 14$ can be satisfied if:
   a. $p \leq 6, p = -1$
   b. $p = 6, p = -2$
   c. $p \leq 6, p \leq 1$
   d. $p \geq 6, p = 1$

www.StudyGuideIndia.com

115. Answer the question based on the following Table.

Relative Sweeteners of Different Substances			
Lactose	0.16	Maltose	0.32
Glucose	0.74	Sucrose	1.00
Saccharin	675.00		

What is the ratio of glucose to lactose in a mixture as sweet as maltose?

a. 8: 21
b. 1: 3
c. 3: 2
d. 16: 9

116. A colourless cube is painted blue and then cut parallel to sides to form two rectangles solids of equal volume. What percentage of surface area of each of new solids is not printed blue?

a. 25
b. 16
c. 20
d. 18

117. There are 10 stations on a railway line. The number of different journey tickets that are required by the authorities is

a. 101
b. 90
c. 81
d. 10

118. A and B throw one dice for a stake of Rs.11, which is to be won by the player who first throws a six. The game ends when stake is won by A or B. If A has the first throw, what are their respective expectations?

a. 5 and 6
b. 6 and 5
c. 11 and 10
d. 10 and 1

119. Which investment gives a better return, assuming the face value of shares to be Rs. 10?

A. 5% stock at 75, subject to 30% income tax
B. 4% stock at 90, tax free

a. B
b. A
c. Both A and B
d. None of these

www.StudyGuideIndia.com

120. Four stacks containing equal number of chips are to be made from 11 orange, 9 white, 13 black and 7 yellow chips. If all of these chips are used and each stack contains at least one chip of each color, what is the maximum number of white chips in any one stack?
   a. 3
   b. 4
   c. 5
   d. 6

121. A 14.4 kg. gas cylinder runs for 104 hours when the smaller burner on the gas stove is fully opened while it runs for 80 hours when the larger burner on the gas stove is fully opened. Which of these values are closest to the percentage difference in the usage of gas per hour, of the smaller burner over the larger burner?
   a. 26.23%
   a. 30%
   b. 32.23%
   c. 23.07%

122. Study the questions and the statements given below. Decide whether any information provided in the statement(s) is redundant and/or can be dispensed with, to answer it.

If 7 is added to numerator and denominator each of fraction a/b, will the new fraction be less than the original one?

Statement I: a = 73, b = 103
Statement II: The average of a and b is less than b
Statement III: a − 5 is greater than b - 5

   a. II and either I or III
   b. Only I or II
   c. Any two of them
   d. Only one of them

123. Coefficient of variation is useful to study

   a. Risk
   b. Disparity
   c. Consistency
   d. All of the above

124. A cyclist drove one kilometer, with the wind in his back, in three minutes and drove the same way back, against the wind in four minutes. If we assume that the cyclist always puts constant force on the pedals, how much time would it take him to drive one kilometer without wind?

   a. 2 1/3
   b. 3 3/7
   c. 2 3/7
   d. 3 7/12

www.StudyGuideIndia.com

125. A, B and C started a business by investing 1/2, 1/3rd and 1/6th of the capital respectively. After 1/3rd of the total time, A withdrew his capital completely and after 1/4th of the total time B withdrew his capital. C kept his capital for the full period. The ratio in which total profit is to be divided amongst the partners is
   a. 1: 2: 1
   b. 4: 1: 4
   c. 2: 1: 2
   d. 1: 2: 2

126. A number lock consists of 3 rings each marked with 10 different numbers. In how many cases the locks cannot be opened?
   a. 3^{10}
   b. 103
   c. 30
   d. 999

127. A person buys 18 local tickets for Rs. 110. Each first class ticket costs Rs. 10 and each second class ticket costs Rs. 3. What will another lot of 18 tickets in which the number of first class and second class tickets are interchanged cost?
   a. 112
   b. 118
   c. 121
   d. 124

128. A clock loses 12 minutes every 24 hours. It is set right at 7:25 p.m. on Monday. What will be the time when clock shows 1:45 p.m. the following day?
   a. 1:20:35 p.m.
   b. 1:35:50 p.m.
   c. 1:25:35 p.m.
   d. None of these

129. In a row at a bus stop, A is 7th from the left and B is 9th from the right. They both interchange their positions. A becomes 11the from the left. How many people are there in the row?
   a. 18
   b. 19
   c. 20
   d. 21

130. A merchant wants to make profit by selling food grains. Which of the following will maximize his profit?
   I. Sell product at 30% profit
   II. Increase the price by 15% over the cost price and reduce weight by 15%
   III. Use 700 gm of weight instead of 1 kg.
   IV. Mix 30% impurities in grains and sell it at cost price

   a. III
   b. II and I
   c. II
   d. All give the same profit

www.StudyGuideIndia.com

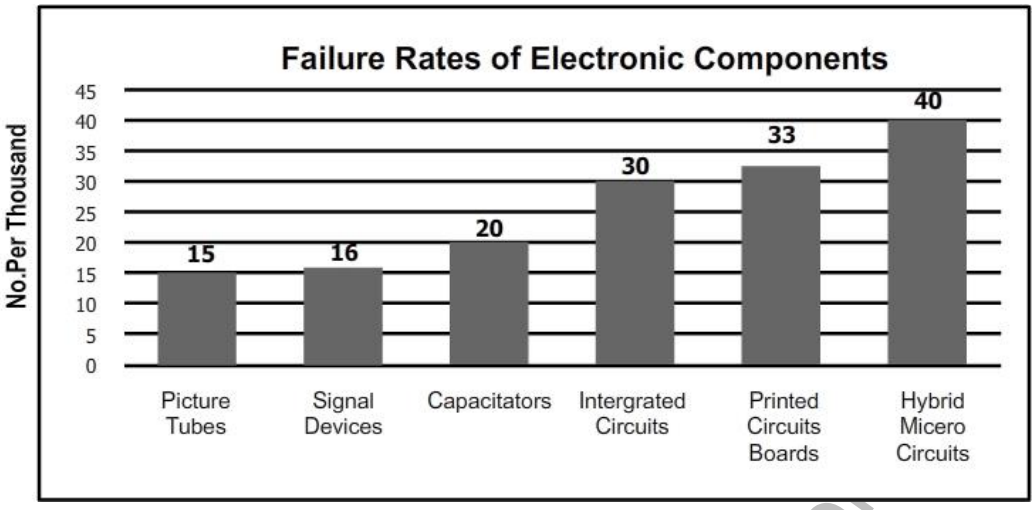

Directions for Questions No.131-134: Study the following chart carefully and answer.

131. From the failure data of electronics components presented here, which statement is true?
   a. Integrated circuits and Printed circuit boards are more reliable.
   b. Capacitors are more reliable than pictures tubes.
   c. Higher number of components failures is likely to be due to pictures tubes.
   d. The least reliable component is Hybrid Micro circuits.

132. Which of the following components has a failure rate 25% more than that of signal devices
   a. Pictures tubes
   b. Capacitors
   c. Integrated circuits
   d. Printed Circuits boards.

133. Lowest priority for investing in any changes or additions to the component manufacturing units, in the company's investment plans, may be given to the following:
   a. Printed circuits boards and hybrid micro circuits.
   b. Capacitors and integrated circuits.
   c. Pictures tubes and signal devices
   d. Signal devices and capacitors

134. For the equipments using Integrated Circuit Board: 400, Capacitors: 240 and Printed Circuits boards: 120 to run with minimum downtime, how many spares should be kept in the store respectively?
   a. 12, 4, 3
   b. 12, 5, 4
   c. 5, 12, 4
   d. 12, 4, 4

135. The water from a roof, 9 sq. metres in area, flows down to a cylindrical container of 900 cm^2 base. To what height will the water rise in cylinder if there is a rainfall of 0.1 mm?
   a. 0.1cm
   b. 0.1 metre
   c. 0.11 cm
   d. 1 cm

www.StudyGuideIndia.com